Las matemáticas

1	uno	6	seis
2	dos	7	siete
3	tres	8	ocho
4	cuatro	9	nueve
5	cinco	10	diez

Fill in the missing numbers to make each pair add up to ten:

1. 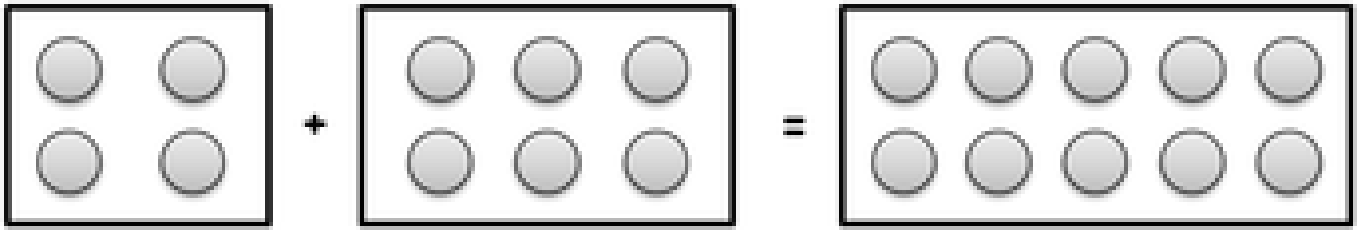

cuatro ___ ___ ___ ___ diez

2. 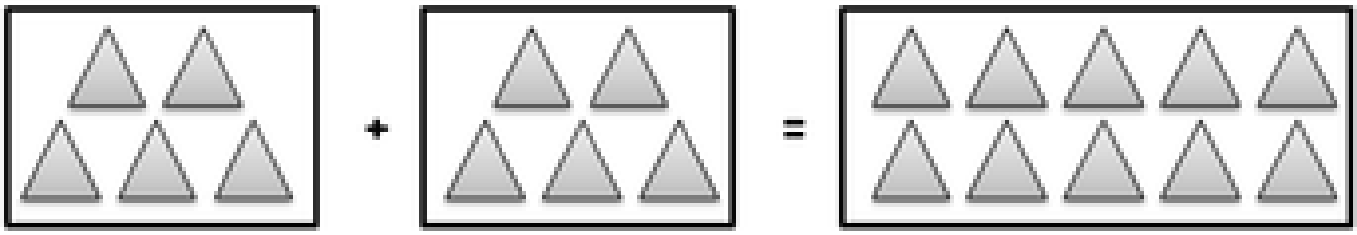

cinco ___ ___ ___ ___ ___ diez

3. 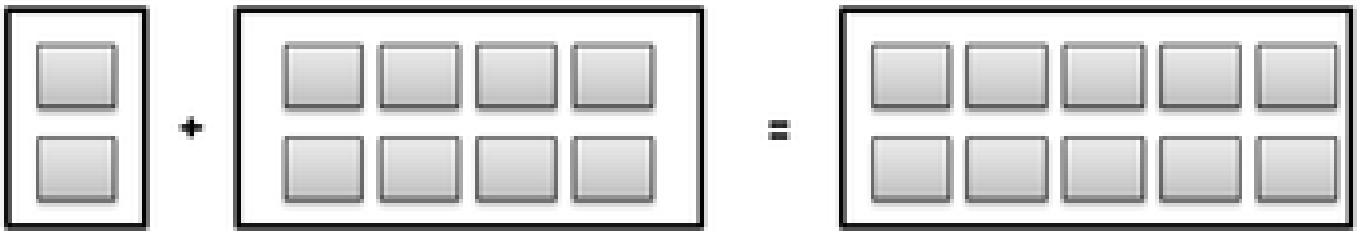

dos ___ ___ ___ ___ diez